Available Marks	Total Marks Gained
100	

NZMEB
sound values

Entrant Name

New Zealand Music Examinations Board

THEORY - SECOND GRADE

Time: 9.30am- 11.00am **Saturday 7th May 2011**

Time Allowed: 1 ½ Hours

Write your name in the box labelled 'Entrant Name'

Question 1	TIME and RHYTHM	Total Marks 20	

A 5

Add a rest or rests at each of the places marked * to make the bars complete

a)

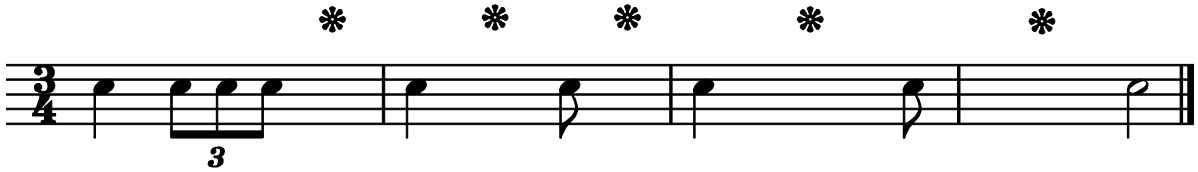

4

b)

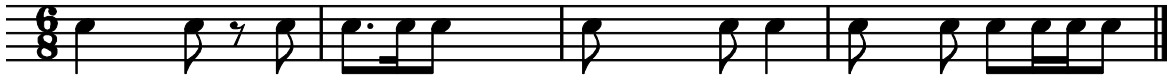

3

c)

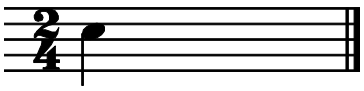

d)

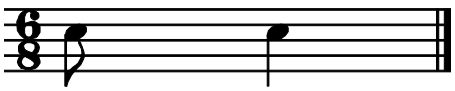

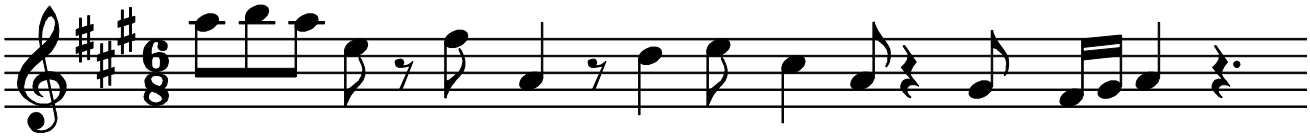

B 4

Add the missing barlines to the following, which starts on the first beat of the bar

C 4

Write a time signature for each of the following:

a)

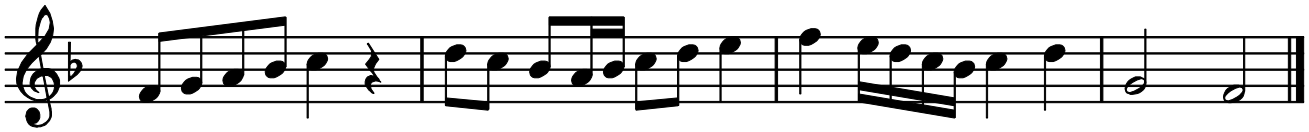

b)

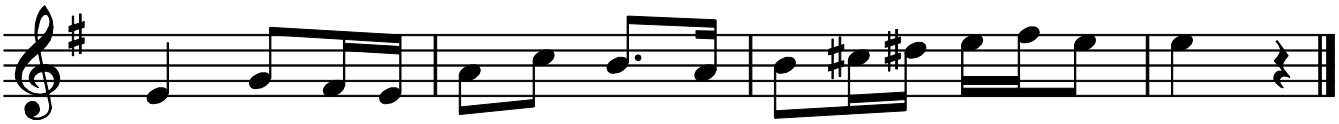

Question 2	KEYS and SCALES	Total Marks 14	

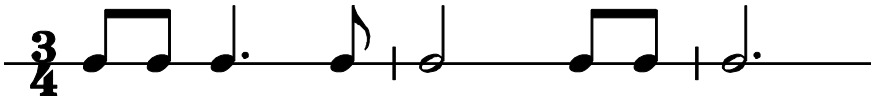

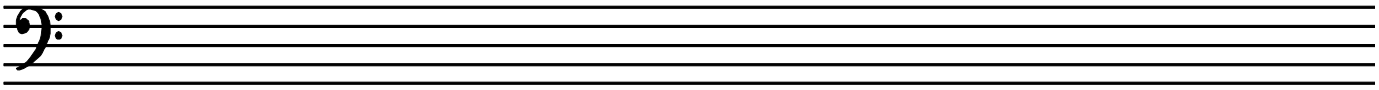

A | **5** | |

Write the scale of A major

- Write the scale descending
- Use the given rhythm pattern
- Write the key signature
- Complete the scale with a double barline

Rhythm Pattern

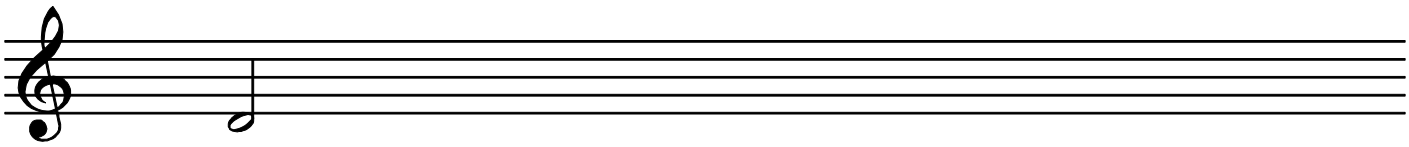

B | **5** | |

Write the minor scale that begins on the given note.

- Write the key signature
- Write one octave ascending
- Use minims
- Mark each tone with a slur
- Complete the scale with a double barline

C | **4** | |

For each of the following write

- the key signature
- the tonic triad

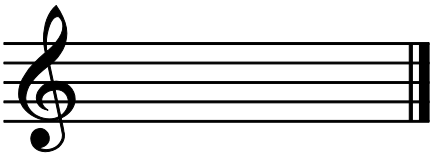

D minor

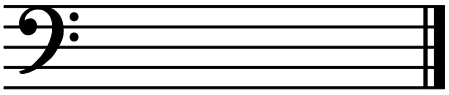

A Major

Question 3	INTERVALS and TRIADS	Total Marks 18	

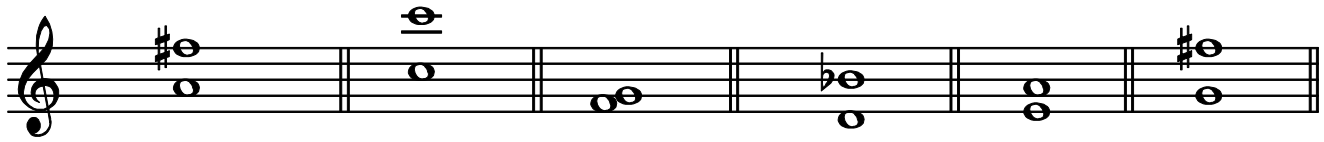

A | **12** | |

Name each of these following intervals by number and quality (eg Major 6th)

Number: _____

Quality: _____

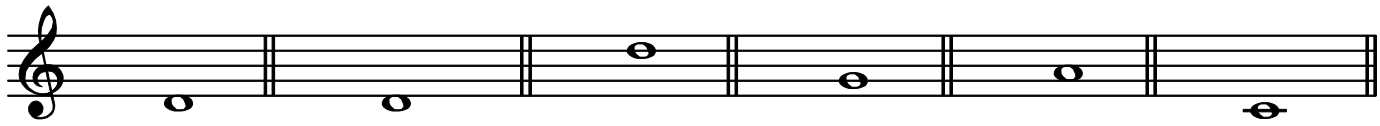

B | **6** | |

Write these intervals above the given notes.

Minor 6th Major 3rd Perfect 5th Major 7th Major 6th Perfect 8ve

Question 4	MEMORY	Total Marks 12	

A | **12** | |

Write the whole melody of 'Pokarekare Ana' from memory

- Do not write the words
- Use the treble clef
- Mark the phrasing

Question 5	TRANSPOSITION	Total Marks 10	

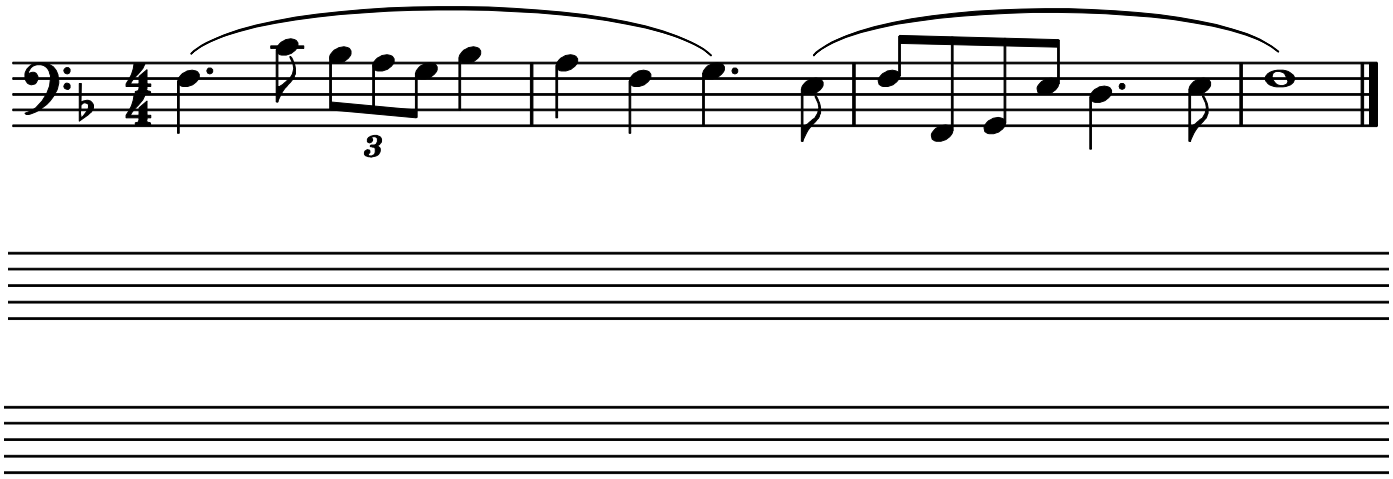

A | **10** |

Transpose this melody up into the key of A major. Add the new key signature.

Question 6	COMPOSITION	Total Marks 8	

A | **8** |

Place a barline before each accented syllable or word in the following couplet.

In the sun you could see the breeze
Rustling the leaves of the Kauri trees

Question 7	MUSICAL KNOWLEDGE	Total Marks 18	

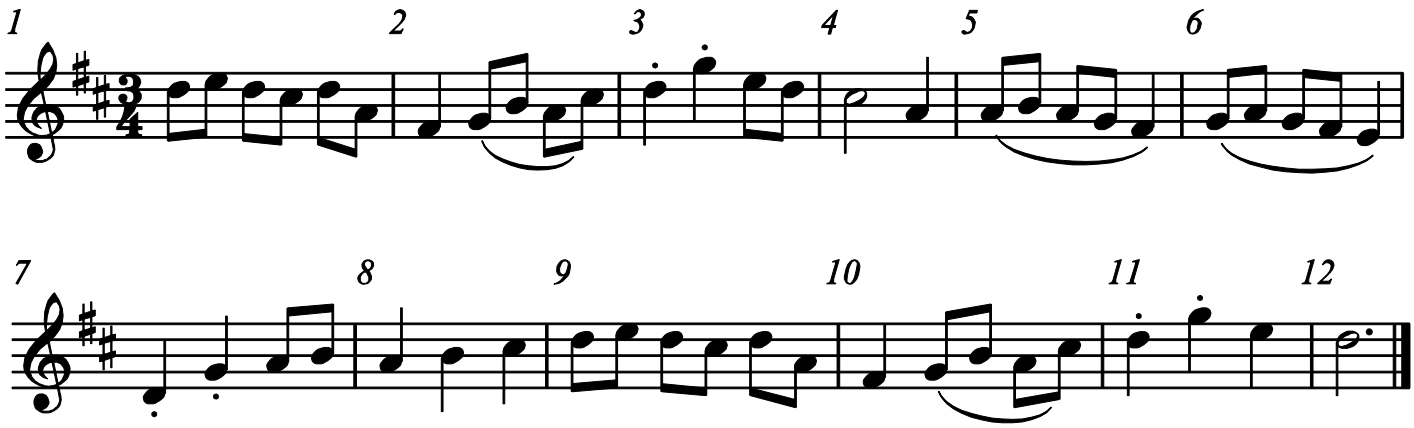

A | **10** | |

There are twelve bars in the melody below. Study it carefully then answer the questions that follow.

1)	Add a word to show that the melody is to be played very fast.	**1**	
2)	Add a pause sign above the note in bar 12.	**1**	
3)	Add a sign below bar 10 to show that the melody is getting gradually softer.	**1**	
4)	Add a tie at a suitable place.	**1**	
5)	What is the meaning of the signs above beats 1 and 2 in bar 3? _____ _____	**1**	
6)	Add an accent sign above beats 2 and 3 in bar 8.	**1**	
7)	Name the form of the melody _____	**2**	
8)	Mark the sections of the melody with the letters A B or A B A	**2**	

Question 7	GENERAL KNOWLEDGE contd.	

B | **8** |

Give the English meanings of the following terms:

1) *Lento* _____

2) *Allegretto* _____

3) *Allargando* _____

4) *Piu mosso* _____

5) *Dal segno* _____

6) *Cantabile* _____

7) *Accelerando* _____

8) *Senza* _____