Available Marks	Total Marks Gained
100	

NZMEB
sound values

Entrant Name

New Zealand Music Examinations Board

THEORY - THIRD GRADE

Time: 9.30am- 11.30am **Saturday 13th June 2020**

Time Allowed: 2 Hours

Write your name in the box labelled 'Entrant Name'

Question 1	TIME and RHYTHM	Total Marks 12	

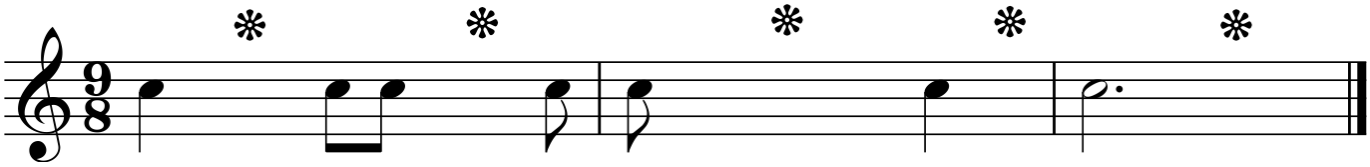

A **8**

Add a rest or rests at each of the places marked * to make the bars complete

B **4**

Add a time signature to each of these one bar rhythms

a)

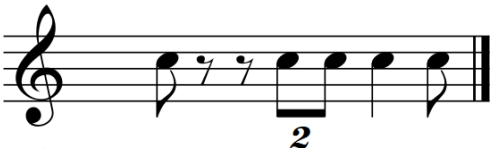

b)

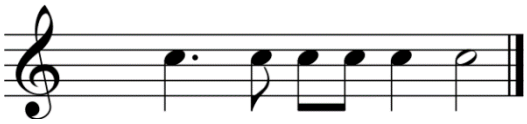

c)

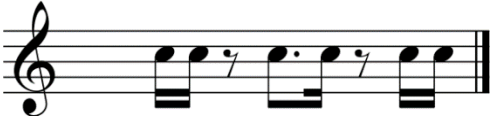

d)

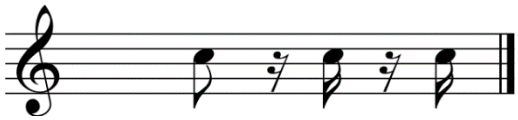

Question 2	KEYS and SCALES	Total Marks 14	

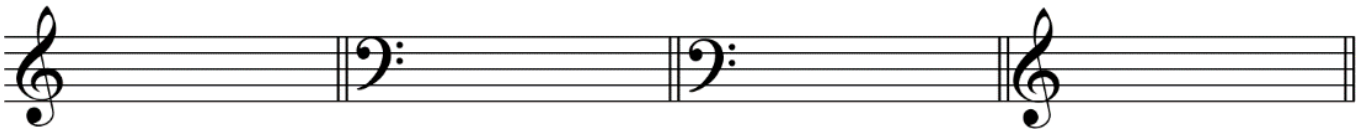

A **6**

Write the key signatures and the named notes below as crotchets.

C minor	A flat major	E major	G minor
Leading note	Submediant	Supertonic	Dominant

Question 2	KEYS and SCALES contd.	

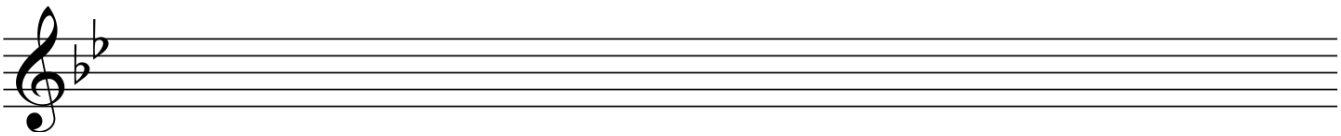

B | **4** | |

Write the harmonic minor scale with the given key signature.

- Use minims
- Write two octaves descending
- Mark each semitone with a slur
- Complete the scale with a double barline

C | **4** | |

Name the two keys that have the given key signatures on the staves below.

a) 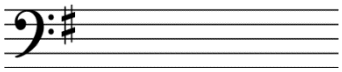

Keys:

1 _____

2 _____

b) 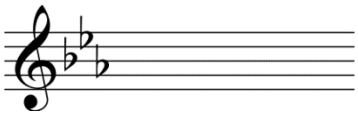

Keys:

1 _____

2 _____

Question 3	INTERVALS	Total Marks 10	

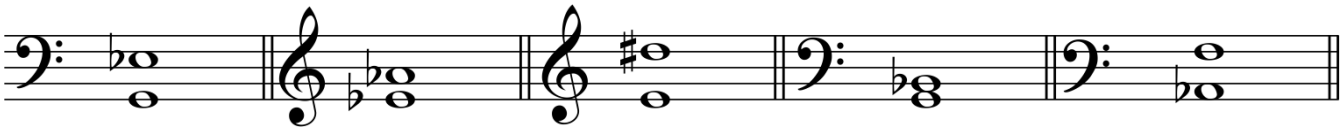

A | **5** | |

Underneath each of the intervals below write its full name - (e.g. Major 6th, Perfect 4th)
In each case the lower note is the key note.

_____

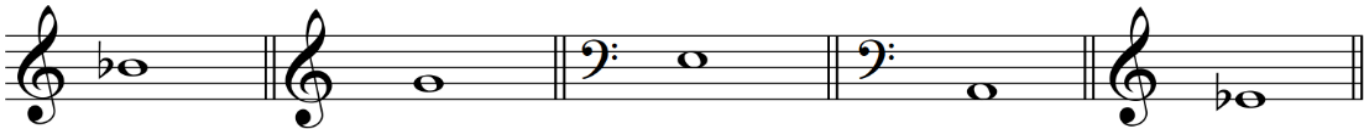

B | **5** | |

Write these intervals above the given tonic notes.

Perfect 4th | Major 7th | Minor 6th | Major 3rd | Perfect 5th

Question 4	TRIADS and CADENCES	Total Marks 20	

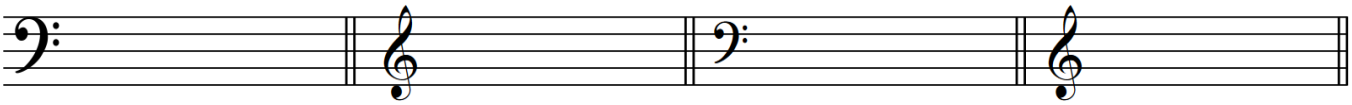

A | **8** |

Write the following triads

- Use accidentals
- Use semibreves

G minor	B flat major	E flat major	C minor
Tonic triad	Dominant triad	Subdominant triad	Dominant triad
Root position	First inversion	First inversion	Root position

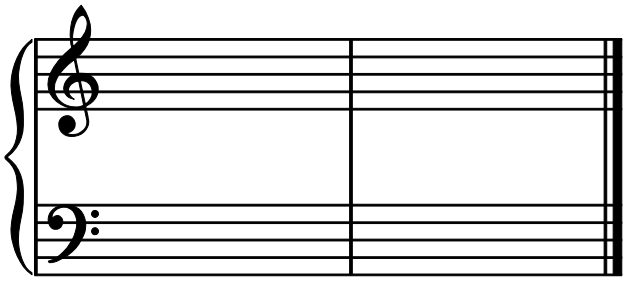

B | **12** |

Write these cadences using key signatures. Use minims.

G minor
Perfect cadence
Four part vocal style

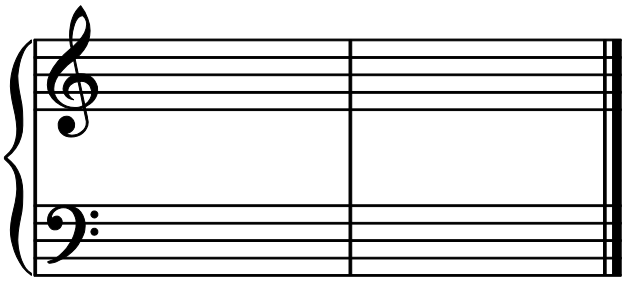

A flat major
Plagal cadence
Four part vocal style

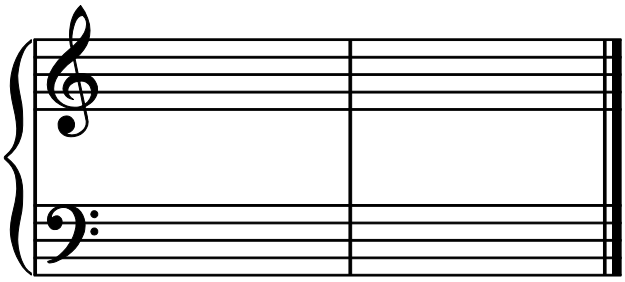

C minor
Plagal cadence
Pianoforte style

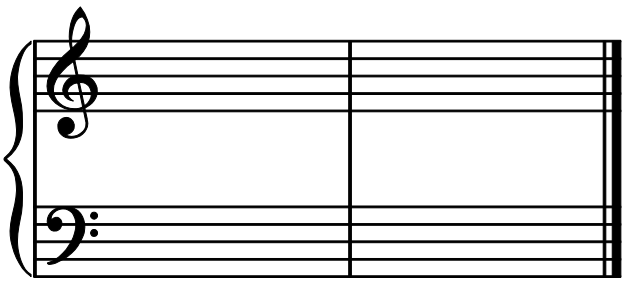

E major
Perfect cadence
Pianoforte style

Question 5	COMPOSITION	Total Marks 12	

EITHER | **12** | |

Write a suitable rhythmic pattern to the following couplet

- Write the words clearly under the notes
- Use hyphens for words with more than one syllable
- Write the time signature

The notes of this scale are tricky to play
The tones and the semitones in my fingers won't stay!

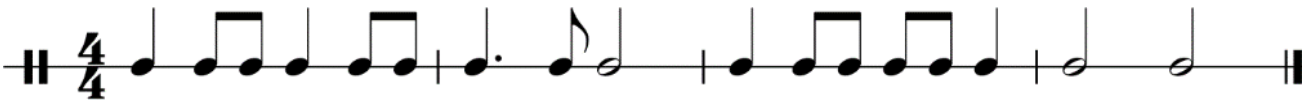

OR | **12** | |

Write a melody in E flat major using the following rhythm.

- Write the key signature
- Add appropriate phrasing

Question 6	MUSICAL KNOWLEDGE	Total Marks 16	

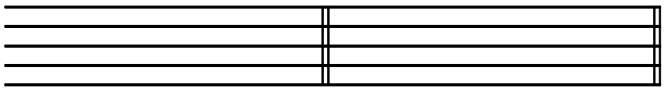

A | 2 |

Using an appropriate clef, write the range of each of the following voices in normal choral writing

Soprano Voice Tenor Voice

B | 4 |

Give the English meaning of these terms

i. Largamente _____

ii. Calando _____

iii. Sempre _____

iv. Tranquillo _____

C | 4 |

Explain these signs and terms

i. Una corda _____

ii. Main droite (m.d.)_____

iii. Opus _____

iv. Loco_____

D | 6 |

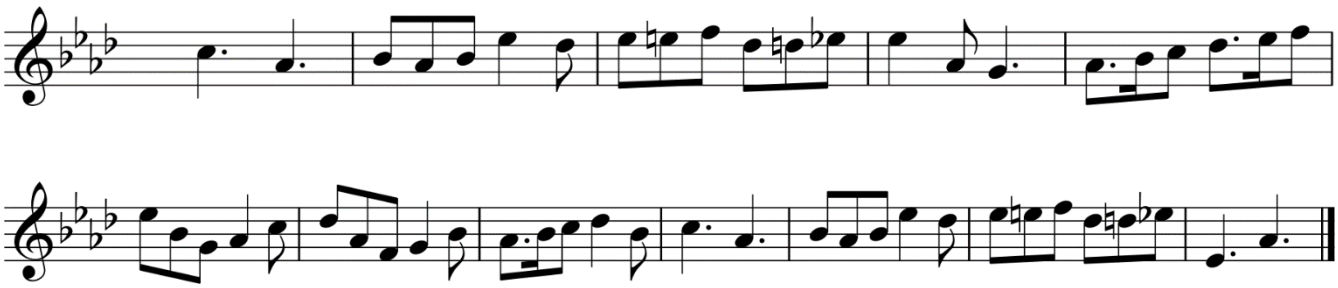

Study the melody below then answer the questions

a) Name the form of the melody and mark the sections with the letters ABA or AB | 1 |

_____

b) Mark the sequence using brackets | 1 |

c) Write the time signature at the beginning of the melody | 1 |

d) Describe the time signature _____ | 1 |

e) Mark a tie at an appropriate place | 1 |

f) Name the main key of the melody _____ | 1 |

Question 7a	MEMORY	Total Marks 8	

A | **8** | |

Write the melody of "Now is the Hour"

- Do not write the words
- Include the phrasing

Question 7b	TRANSPOSITION	Total Marks 8	

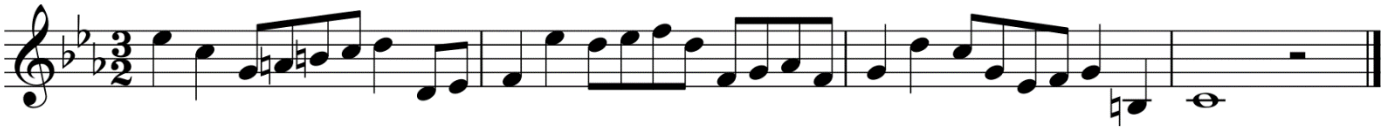

B | **8** | |

Transpose this melody up into the key of G minor.

- Write the new key signature.